Christ Church Grammar School

2020
TEST 3

MATHEMATICS SPECIALIST Year 12

Section One:
Calculator-free

Your name _____ _

Teacher's name _____

Time and marks available for this section

Reading time for this section:	2 minutes
Working time for this section:	15 minutes
Marks available:	16 marks

Materials required/recommended for this section

To be provided by the supervisor
This Question/Answer Booklet
Formula Sheet

To be provided by the candidate
Standard items: pens (blue/black preferred), pencils (including coloured), sharpener, correction fluid/tape, eraser, ruler, highlighters

Special items: nil

Important note to candidates

No other items may be taken into the examination room. It is **your** responsibility to ensure that you do not have any unauthorised notes or other items of a non-personal nature in the examination room. If you have any unauthorised material with you, hand it to the supervisor **before** reading any further.

Instructions to candidates

1. The rules of conduct of the CCGS assessments are detailed in the Reporting and Assessment Policy. Sitting this assessment implies that you agree to abide by these rules.

2. Write your answers in this Question/Answer Booklet using a blue/black pen. Do not use erasable/gel pens

3. Answer all questions.

4. You must be careful to confine your response to the specific question asked and to follow any instructions that are specified to a particular question.

5. Supplementary pages for the use of planning/continuing your answer to a question have been provided at the end of this Question/Answer booklet. If you use these pages to continue an answer, indicate at the original answer where the answer is continued, i.e. give the page number.

6. **Show all your working clearly**. Your working should be in sufficient detail to allow your answers to be checked readily and for marks to be awarded for reasoning. Incorrect answers given without supporting reasoning cannot be allocated any marks. For any question or part question worth more than two marks, valid working or justification is required to receive full marks. If you repeat an answer to any question, ensure that you cancel the answer you do not wish to have marked.

7. It is recommended that **you do not use pencil**, except in diagrams.

Question 1 **(6 marks)**

Determine:

(a) $\int sin^2 x \ dx.$ (2 marks)

(b) $\int \frac{8}{4-x^2} dx.$ (4 marks)

Question 2 **(6 marks)**

(a) Solve the system of linear equations below. (3 marks)

$$2x + y - 3z + 7 = 0$$
$$x + z - 7 = 0$$
$$3y - z + 7 = 0$$

Question 2 continued

(b) Consider another system of linear equations, where one of the coefficients is k, $k \in \mathbb{R}$.

$$x + y + z = 0$$
$$2x + z = 2$$
$$y + kz = -5$$

It can be shown that the solutions, in terms k, to this system of equations are:

$x = \frac{2k+3}{2k-1}$ $\quad$ $y = \frac{5-2k}{2k-1}$ $\quad$ $z = \frac{8}{1-2k}$

Explain whether this system of equations will have a unique solution for all real values of k. If not, then explain the geometric interpretation of this. (3 marks)

Question 3

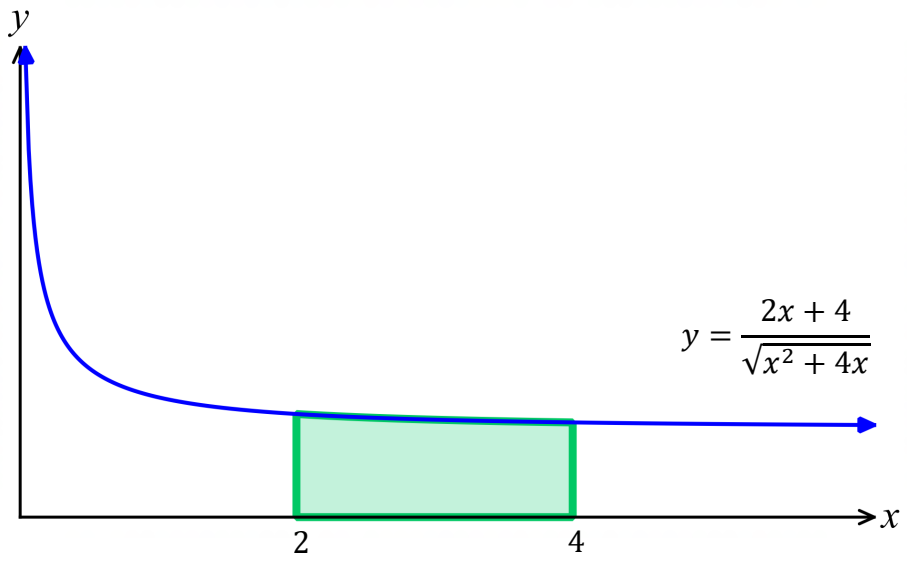

(4 marks)

Calculate the exact area of the shaded region shown below in square units.

End of questions

Christ Church Grammar School

2020
TEST 3

MATHEMATICS SPECIALIST Year 12

Section Two:
Calculator-assumed

Your name _____ _

Teacher's name _____

Time and marks available for this section

Reading time for this section:	3 minutes
Working time for this section:	25 minutes
Marks available:	24 marks

Materials required/recommended for this section

To be provided by the supervisor
This Question/Answer Booklet
Formula Sheet

To be provided by the candidate
Standard items: pens (blue/black preferred), pencils (including coloured), sharpener, correction fluid/tape, eraser, ruler, highlighters

Special items: drawing instruments, templates, and up to three calculators approved for use in this assessment

Important note to candidates

No other items may be taken into the examination room. It is **your** responsibility to ensure that you do not have any unauthorised notes or other items of a non-personal nature in the examination room. If you have any unauthorised material with you, hand it to the supervisor **before** reading any further.

Instructions to candidates

1. The rules of conduct of the CCGS assessments are detailed in the Reporting and Assessment Policy. Sitting this assessment implies that you agree to abide by these rules.

2. Write your answers in this Question/Answer Booklet using a blue/black pen. Do not use erasable/gel pens

3. Answer all questions.

4. You must be careful to confine your response to the specific question asked and to follow any instructions that are specified to a particular question.

5. Supplementary pages for the use of planning/continuing your answer to a question have been provided at the end of this Question/Answer booklet. If you use these pages to continue an answer, indicate at the original answer where the answer is continued, i.e. give the page number.

6. **Show all your working clearly**. Your working should be in sufficient detail to allow your answers to be checked readily and for marks to be awarded for reasoning. Incorrect answers given without supporting reasoning cannot be allocated any marks. For any question or part question worth more than two marks, valid working or justification is required to receive full marks. If you repeat an answer to any question, ensure that you cancel the answer you do not wish to have marked.

7. It is recommended that **you do not use pencil**, except in diagrams.

Question 4 **(7 marks)**

(a) Show $\int \frac{x}{2x^2+3x}\,dx = \frac{1}{2}ln|2x+3| + c$. (2 marks)

(a) Determine $\int \left((sec^2(1-x) + \left(\frac{1}{3x-1}\right)\right) dx$. (2 marks)

(b) A solid is formed by rotating the curve with equation $y = (x-1)e^{2x}$ between $x = 0$ and $x = 1$ through 2π radians about the x –axis. Determine the exact value of the volume of this solid. (3 marks)

Question 5 **(12 marks)**

The position of a particle in two-dimensional space is given by

$$\boldsymbol{r}(t) = 2\cos t\,\boldsymbol{i} - 2\cos 2t\,\boldsymbol{j},$$

where $|\boldsymbol{r}(t)|$ is given in metres and t in minutes since the motion began.

(a)

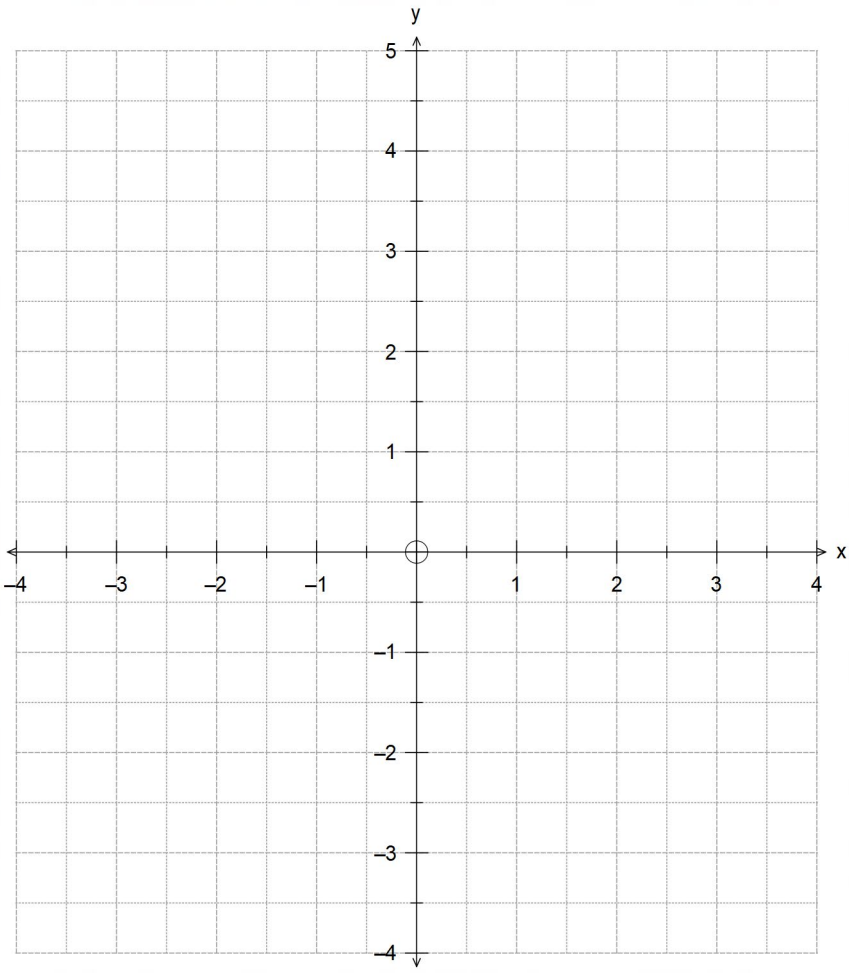

Draw the path traced by the particle on the axes provided below. (3 marks)

(b) State the time it takes for the particle to complete one full cycle of motion. (1 mark)

Question 5 continued

(c) Determine the position vector and velocity vector of the particle at the instant where $x = 1$ for the first time. Draw and label these vectors on the same diagram drawn in part (a). (6 marks)

(d) Calculate the magnitude of acceleration of the particle at time $t = \frac{\pi}{6}$. (2 marks)

Question 6 **(5 marks)**

The position of a particle at time t is given by the parametric equations

$$x = t\cos t\,, \qquad y = t\sin t\,, \qquad t \geq 0.$$

(a) Determine an expression for the instantaneous speed of the particle. (3 marks)

Question 6 continued

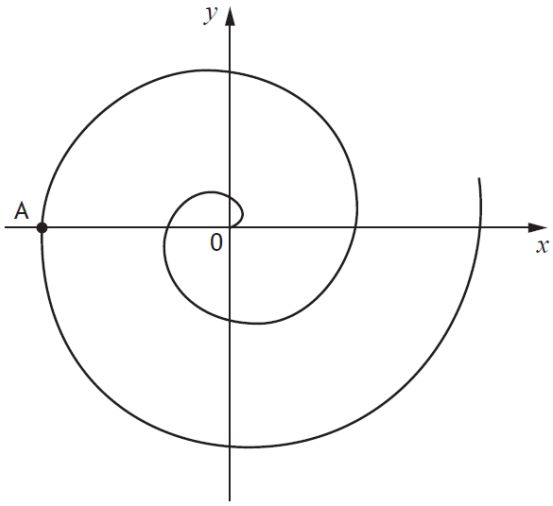

The diagram below shows the path that the particle takes.

(b) Calculate the instantaneous speed of the particle at point A. (2 marks)

End of questions